Comparing Fraction Relative Size

Name:

Solve each problem. Answer with the fraction.

1) Which has the greater capacity? $^{7}/_{8}$ of a cup or $^{2}/_{8}$ of a gallon?

2) Which is shorter? $^{3}/_{6}$ of a minute or $^{2}/_{6}$ of an hour?

3) A bedroom garbage can weighed $^{3}/_{4}$ of a pound. A bathroom garbage can weighed $^{1}/_{4}$ of a pound. Which is more?

4) Which is the larger amount? $^{4}/_{10}$ of a dollar or $^{8}/_{10}$ of a dollar?

5) Which has more people? A car that is $^{3}/_{4}$ full or a car that is $^{1}/_{4}$ full?

6) Which is heavier? $^{3}/_{5}$ of a gram or $^{1}/_{5}$ of a kilogram?

7) Which has less water? A swimming pool that is $^{5}/_{10}$ full or a glass that is $^{9}/_{10}$ full?

8) Katie spent $^{1}/_{9}$ of a month working on her science fair project while Jerry spent $^{2}/_{9}$ of a day. Which amount is less time?

9) Which is less full? A dump truck that is $^{1}/_{10}$ full or one that is $^{7}/_{10}$ full?

10) Which is longer? $^{2}/_{3}$ of an hour or $^{1}/_{3}$ of a day?

11) Which has less people? A football stadium when it is $^{4}/_{10}$ full or when it is $^{3}/_{10}$ full?

12) Which is shorter? $^{6}/_{10}$ of an meter or $^{1}/_{10}$ of a meter?

13) A lawn mower gas tank is $^{2}/_{3}$ full. An airplane gas tank is $^{1}/_{3}$ full. Which will take longer to fill up?

14) Which will be quieter? When a stereo is $^{4}/_{8}$ full volume or when it is $^{6}/_{8}$ full volume?

15) Which is heavier? A shopping cart that is $^{4}/_{6}$ full of sodas or a shopping cart that is $^{1}/_{6}$ full of sodas?

Answers

1. _____
2. _____
3. _____
4. _____
5. _____
6. _____
7. _____
8. _____
9. _____
10. _____
11. _____
12. _____
13. _____
14. _____
15. _____

1-10	93	87	80	73	67	60	53	47	40	33
11-15	27	20	13	7	0					

Comparing Fraction Relative Size

Name: **Answer Key**

Solve each problem. Answer with the fraction.

1) Which has the greater capacity? $^{7}/_{8}$ of a cup or $^{2}/_{8}$ of a gallon?

2) Which is shorter? $^{3}/_{6}$ of a minute or $^{2}/_{6}$ of an hour?

3) A bedroom garbage can weighed $^{3}/_{4}$ of a pound. A bathroom garbage can weighed $^{1}/_{4}$ of a pound. Which is more?

4) Which is the larger amount? $^{4}/_{10}$ of a dollar or $^{8}/_{10}$ of a dollar?

5) Which has more people? A car that is $^{3}/_{4}$ full or a car that is $^{1}/_{4}$ full?

6) Which is heavier? $^{3}/_{5}$ of a gram or $^{1}/_{5}$ of a kilogram?

7) Which has less water? A swimming pool that is $^{5}/_{10}$ full or a glass that is $^{9}/_{10}$ full?

8) Katie spent $^{1}/_{9}$ of a month working on her science fair project while Jerry spent $^{2}/_{9}$ of a day. Which amount is less time?

9) Which is less full? A dump truck that is $^{1}/_{10}$ full or one that is $^{7}/_{10}$ full?

10) Which is longer? $^{2}/_{3}$ of an hour or $^{1}/_{3}$ of a day?

11) Which has less people? A football stadium when it is $^{4}/_{10}$ full or when it is $^{3}/_{10}$ full?

12) Which is shorter? $^{6}/_{10}$ of an meter or $^{1}/_{10}$ of a meter?

13) A lawn mower gas tank is $^{2}/_{3}$ full. An airplane gas tank is $^{1}/_{3}$ full. Which will take longer to fill up?

14) Which will be quieter? When a stereo is $^{4}/_{8}$ full volume or when it is $^{6}/_{8}$ full volume?

15) Which is heavier? A shopping cart that is $^{4}/_{6}$ full of sodas or a shopping cart that is $^{1}/_{6}$ full of sodas?

Answers

1. $^{2}/_{8}$
2. $^{3}/_{6}$
3. $^{3}/_{4}$
4. $^{8}/_{10}$
5. $^{3}/_{4}$
6. $^{1}/_{5}$
7. $^{9}/_{10}$
8. $^{2}/_{9}$
9. $^{1}/_{10}$
10. $^{1}/_{3}$
11. $^{3}/_{10}$
12. $^{1}/_{10}$
13. $^{1}/_{3}$
14. $^{4}/_{8}$
15. $^{4}/_{6}$

1-10	93	87	80	73	67	60	53	47	40	33
11-15	27	20	13	7	0					

Comparing Fraction Relative Size

Name:

Solve each problem. Answer with the fraction.

1) Isabel spent $^{2}/_{7}$ of a week working on her science fair project while Will spent $^{4}/_{7}$ of a week on his project. Which amount is less time?

2) Which is longer? $^{3}/_{4}$ of an inch or $^{2}/_{4}$ of a mile?

3) Which has the smaller capacity? $^{7}/_{8}$ of a gallon or $^{1}/_{8}$ of a gallon?

4) Which has less people? A football stadium when it is $^{1}/_{3}$ full or when it is $^{2}/_{3}$ full?

5) Which will be quieter? A stereo system that is $^{5}/_{8}$ full volume or an mp3 player that is turned up to $^{7}/_{8}$ full volume?

6) Which is longer? $^{3}/_{4}$ of a minute or $^{1}/_{4}$ of an hour?

7) After a year Sam had grown $^{3}/_{4}$ of a foot taller and Debby had grown $^{2}/_{4}$ of a foot taller. Which is more?

8) Which has more water? A pond that is $^{3}/_{7}$ full or a pond that is $^{1}/_{7}$ full?

9) Which has less water? A swimming pool that is $^{1}/_{7}$ full or a glass that is $^{4}/_{7}$ full?

10) Which is heavier? $^{5}/_{10}$ of a gram or $^{4}/_{10}$ of a kilogram?

11) A bag of lemons made $^{3}/_{5}$ of a gallon of lemon juice. A bag of oranges made $^{2}/_{5}$ of a gallon of orange juice. Which amount is less?

12) Which is heavier? A $^{6}/_{8}$ pound red bowling ball or a $^{5}/_{8}$ pound blue bowling ball?

13) Which is longer? $^{3}/_{5}$ of a minute or $^{2}/_{5}$ of an minute?

14) Which is the bigger amount? $^{7}/_{10}$ of ten dollars or $^{4}/_{10}$ of a hundred dollars?

15) Which is shorter? $^{6}/_{10}$ of an millimeter or $^{2}/_{10}$ of a meter?

Answers

1. _____
2. _____
3. _____
4. _____
5. _____
6. _____
7. _____
8. _____
9. _____
10. _____
11. _____
12. _____
13. _____
14. _____
15. _____

1-10	93	87	80	73	67	60	53	47	40	33
11-15	27	20	13	7	0					

Solve each problem. Answer with the fraction.

1) Isabel spent $^{2}/_{7}$ of a week working on her science fair project while Will spent $^{4}/_{7}$ of a week on his project. Which amount is less time?

2) Which is longer? $^{3}/_{4}$ of an inch or $^{2}/_{4}$ of a mile?

3) Which has the smaller capacity? $^{7}/_{8}$ of a gallon or $^{1}/_{8}$ of a gallon?

4) Which has less people? A football stadium when it is $^{1}/_{3}$ full or when it is $^{2}/_{3}$ full?

5) Which will be quieter? A stereo system that is $^{5}/_{8}$ full volume or an mp3 player that is turned up to $^{7}/_{8}$ full volume?

6) Which is longer? $^{3}/_{4}$ of a minute or $^{1}/_{4}$ of an hour?

7) After a year Sam had grown $^{3}/_{4}$ of a foot taller and Debby had grown $^{2}/_{4}$ of a foot taller. Which is more?

8) Which has more water? A pond that is $^{3}/_{7}$ full or a pond that is $^{1}/_{7}$ full?

9) Which has less water? A swimming pool that is $^{1}/_{7}$ full or a glass that is $^{4}/_{7}$ full?

10) Which is heavier? $^{5}/_{10}$ of a gram or $^{4}/_{10}$ of a kilogram?

11) A bag of lemons made $^{3}/_{5}$ of a gallon of lemon juice. A bag of oranges made $^{2}/_{5}$ of a gallon of orange juice. Which amount is less?

12) Which is heavier? A $^{6}/_{8}$ pound red bowling ball or a $^{5}/_{8}$ pound blue bowling ball?

13) Which is longer? $^{3}/_{5}$ of a minute or $^{2}/_{5}$ of an minute?

14) Which is the bigger amount? $^{7}/_{10}$ of ten dollars or $^{4}/_{10}$ of a hundred dollars?

15) Which is shorter? $^{6}/_{10}$ of an millimeter or $^{2}/_{10}$ of a meter?

Answers

1. $^{2}/_{7}$
2. $^{2}/_{4}$
3. $^{1}/_{8}$
4. $^{1}/_{3}$
5. $^{7}/_{8}$
6. $^{1}/_{4}$
7. $^{3}/_{4}$
8. $^{3}/_{7}$
9. $^{4}/_{7}$
10. $^{4}/_{10}$
11. $^{2}/_{5}$
12. $^{6}/_{8}$
13. $^{3}/_{5}$
14. $^{4}/_{10}$
15. $^{6}/_{10}$

1-10	93	87	80	73	67	60	53	47	40	33
11-15	27	20	13	7	0					

Comparing Fraction Relative Size

Name:

Solve each problem. Answer with the fraction.

1) Which is heavier? $^{3}/_{4}$ of a pound or $^{2}/_{4}$ of a ton?

2) Which is shorter? $^{4}/_{5}$ of an millimeter or $^{2}/_{5}$ of a meter?

3) Which is lighter? A shopping cart that is $^{5}/_{8}$ full of sodas or a shopping cart that is $^{6}/_{8}$ full of sodas?

4) Which will be quieter? When a stereo is $^{3}/_{8}$ full volume or when it is $^{1}/_{8}$ full volume?

5) Which is the taller? A glass of water that is $^{2}/_{4}$ of a foot tall or a glass of lemonade that is $^{3}/_{4}$ of a foot tall?

6) Which has more water? A swimming pool that is $^{3}/_{5}$ full or one that is $^{4}/_{5}$ full?

7) Which is lighter? A grocery bag of bowling balls that is $^{1}/_{8}$ full or a grocery bag of feathers that is $^{7}/_{8}$ full?

8) Jogger A ran $^{3}/_{10}$ of a mile in 10 minutes. Jogger B ran $^{6}/_{10}$ of a mile in 10 minutes. Which is the shorter distance?

9) Which is longer? $^{2}/_{4}$ of an hour or $^{1}/_{4}$ of a day?

10) A bag of lemons made $^{2}/_{4}$ of a gallon of lemon juice. A bag of oranges made $^{1}/_{4}$ of a gallon of orange juice. Which amount is more?

11) A kitchen garbage can is $^{4}/_{6}$ full. A garbage truck is $^{3}/_{6}$ full. Which is less full?

12) Which is the larger amount? $^{2}/_{4}$ of a dollar or $^{1}/_{4}$ of a million dollars?

13) A lawn mower gas tank is $^{5}/_{6}$ full. An airplane gas tank is $^{4}/_{6}$ full. Which will take longer to fill up?

14) Which is shorter? $^{2}/_{8}$ of an inch or $^{3}/_{8}$ of an inch?

15) Which is the smaller amount? $^{3}/_{4}$ of ten dollars or $^{2}/_{4}$ of a hundred dollars?

Answers

1. _____
2. _____
3. _____
4. _____
5. _____
6. _____
7. _____
8. _____
9. _____
10. _____
11. _____
12. _____
13. _____
14. _____
15. _____

1-10	93	87	80	73	67	60	53	47	40	33
11-15	27	20	13	7	0					

Comparing Fraction Relative Size

Name: **Answer Key**

Solve each problem. Answer with the fraction.

1) Which is heavier? $^{3}/_{4}$ of a pound or $^{2}/_{4}$ of a ton?

2) Which is shorter? $^{4}/_{5}$ of an millimeter or $^{2}/_{5}$ of a meter?

3) Which is lighter? A shopping cart that is $^{5}/_{8}$ full of sodas or a shopping cart that is $^{6}/_{8}$ full of sodas?

4) Which will be quieter? When a stereo is $^{3}/_{8}$ full volume or when it is $^{1}/_{8}$ full volume?

5) Which is the taller? A glass of water that is $^{2}/_{4}$ of a foot tall or a glass of lemonade that is $^{3}/_{4}$ of a foot tall?

6) Which has more water? A swimming pool that is $^{3}/_{5}$ full or one that is $^{4}/_{5}$ full?

7) Which is lighter? A grocery bag of bowling balls that is $^{1}/_{8}$ full or a grocery bag of feathers that is $^{7}/_{8}$ full?

8) Jogger A ran $^{3}/_{10}$ of a mile in 10 minutes. Jogger B ran $^{6}/_{10}$ of a mile in 10 minutes. Which is the shorter distance?

9) Which is longer? $^{2}/_{4}$ of an hour or $^{1}/_{4}$ of a day?

10) A bag of lemons made $^{2}/_{4}$ of a gallon of lemon juice. A bag of oranges made $^{1}/_{4}$ of a gallon of orange juice. Which amount is more?

11) A kitchen garbage can is $^{4}/_{6}$ full. A garbage truck is $^{3}/_{6}$ full. Which is less full?

12) Which is the larger amount? $^{2}/_{4}$ of a dollar or $^{1}/_{4}$ of a million dollars?

13) A lawn mower gas tank is $^{5}/_{6}$ full. An airplane gas tank is $^{4}/_{6}$ full. Which will take longer to fill up?

14) Which is shorter? $^{2}/_{8}$ of an inch or $^{3}/_{8}$ of an inch?

15) Which is the smaller amount? $^{3}/_{4}$ of ten dollars or $^{2}/_{4}$ of a hundred dollars?

Answers

1. $^{2}/_{4}$
2. $^{4}/_{5}$
3. $^{5}/_{8}$
4. $^{1}/_{8}$
5. $^{3}/_{4}$
6. $^{4}/_{5}$
7. $^{7}/_{8}$
8. $^{3}/_{10}$
9. $^{1}/_{4}$
10. $^{2}/_{4}$
11. $^{4}/_{6}$
12. $^{1}/_{4}$
13. $^{4}/_{6}$
14. $^{2}/_{8}$
15. $^{3}/_{4}$

1-10	93	87	80	73	67	60	53	47	40	33
11-15	27	20	13	7	0					

Comparing Fraction Relative Size

Name:

Solve each problem. Answer with the fraction.

1) Which has the lower capacity? $^{9}/_{10}$ of a milliliter or $^{8}/_{10}$ of a liter?

2) Which has less people? A school bus that is $^{1}/_{5}$ full or a car that is $^{4}/_{5}$ full?

3) Which is the smaller amount? $^{3}/_{4}$ of a dollar or $^{2}/_{4}$ of a dollar?

4) Which is shorter? $^{1}/_{4}$ of an inch or $^{2}/_{4}$ of an inch?

5) Which is lighter? A grocery bag of bowling balls that is $^{2}/_{4}$ full or a grocery bag of feathers that is $^{3}/_{4}$ full?

6) Which has the smaller capacity? $^{14}/_{16}$ of a gallon or $^{5}/_{16}$ of a gallon?

7) Which has more water? A swimming pool that is $^{1}/_{4}$ full or one that is $^{3}/_{4}$ full?

8) Which is heavier? A shopping cart that is $^{1}/_{6}$ full of sodas or a shopping cart that is $^{5}/_{6}$ full of sodas?

9) Which will be louder? When a stereo is $^{1}/_{3}$ full volume or when it is $^{2}/_{3}$ full volume?

10) Which will have more dirt? A dump truck that is $^{1}/_{3}$ full or a wheelbarrow that is $^{2}/_{3}$ full?

11) A kitchen garbage can is $^{3}/_{5}$ full. A garbage truck is $^{2}/_{5}$ full. Which is less full?

12) Which is lighter? $^{2}/_{5}$ of a gram or $^{3}/_{5}$ of a gram?

13) A home driveway is $^{2}/_{3}$ full. A Wal-Mart parking lot is $^{1}/_{3}$ full. Which has more cars?

14) Which has more water? A pond that is $^{1}/_{8}$ full or a pond that is $^{7}/_{8}$ full?

15) A lawn mower gas tank is $^{2}/_{4}$ full. An airplane gas tank is $^{1}/_{4}$ full. Which will take longer to fill up?

Answers

1. _____
2. _____
3. _____
4. _____
5. _____
6. _____
7. _____
8. _____
9. _____
10. _____
11. _____
12. _____
13. _____
14. _____
15. _____

1-10	93	87	80	73	67	60	53	47	40	33
11-15	27	20	13	7	0					

Comparing Fraction Relative Size Name: **Answer Key**

Solve each problem. Answer with the fraction.

1) Which has the lower capacity? $^{9}/_{10}$ of a milliliter or $^{8}/_{10}$ of a liter?

2) Which has less people? A school bus that is $^{1}/_{5}$ full or a car that is $^{4}/_{5}$ full?

3) Which is the smaller amount? $^{3}/_{4}$ of a dollar or $^{2}/_{4}$ of a dollar?

4) Which is shorter? $^{1}/_{4}$ of an inch or $^{2}/_{4}$ of an inch?

5) Which is lighter? A grocery bag of bowling balls that is $^{2}/_{4}$ full or a grocery bag of feathers that is $^{3}/_{4}$ full?

6) Which has the smaller capacity? $^{14}/_{16}$ of a gallon or $^{5}/_{16}$ of a gallon?

7) Which has more water? A swimming pool that is $^{1}/_{4}$ full or one that is $^{3}/_{4}$ full?

8) Which is heavier? A shopping cart that is $^{1}/_{6}$ full of sodas or a shopping cart that is $^{5}/_{6}$ full of sodas?

9) Which will be louder? When a stereo is $^{1}/_{3}$ full volume or when it is $^{2}/_{3}$ full volume?

10) Which will have more dirt? A dump truck that is $^{1}/_{3}$ full or a wheelbarrow that is $^{2}/_{3}$ full?

11) A kitchen garbage can is $^{3}/_{5}$ full. A garbage truck is $^{2}/_{5}$ full. Which is less full?

12) Which is lighter? $^{2}/_{5}$ of a gram or $^{3}/_{5}$ of a gram?

13) A home driveway is $^{2}/_{3}$ full. A Wal-Mart parking lot is $^{1}/_{3}$ full. Which has more cars?

14) Which has more water? A pond that is $^{1}/_{8}$ full or a pond that is $^{7}/_{8}$ full?

15) A lawn mower gas tank is $^{2}/_{4}$ full. An airplane gas tank is $^{1}/_{4}$ full. Which will take longer to fill up?

Answers

1. $^{9}/_{10}$
2. $^{4}/_{5}$
3. $^{2}/_{4}$
4. $^{1}/_{4}$
5. $^{3}/_{4}$
6. $^{5}/_{16}$
7. $^{3}/_{4}$
8. $^{5}/_{6}$
9. $^{2}/_{3}$
10. $^{1}/_{3}$
11. $^{3}/_{5}$
12. $^{2}/_{5}$
13. $^{1}/_{3}$
14. $^{7}/_{8}$
15. $^{1}/_{4}$

1-10	93	87	80	73	67	60	53	47	40	33
11-15	27	20	13	7	0					

Comparing Fraction Relative Size

Name:

Solve each problem. Answer with the fraction.

1) Which is more full? A dump truck that is $^{1}/_{9}$ full or one that is $^{3}/_{9}$ full?

2) Which is longer? $^{4}/_{10}$ of a minute or $^{2}/_{10}$ of an minute?

3) A bedroom garbage basket weighed $^{5}/_{9}$ of a pound. A bathroom garbage basket weighed $^{3}/_{9}$ of a pound. Which is less?

4) Which is the larger amount? $^{1}/_{4}$ of a dollar or $^{2}/_{4}$ of a dollar?

5) A jogger is running $^{6}/_{8}$ full speed. A car is driving $^{3}/_{8}$ full speed. Which is quicker?

6) A lawn mower gas tank is $^{9}/_{10}$ full. An airplane gas tank is $^{4}/_{10}$ full. Which will take shorter time to fill up?

7) Which is lighter? A shopping cart that is $^{3}/_{6}$ full of sodas or a shopping cart that is $^{1}/_{6}$ full of sodas?

8) Which has less water? A pond that is $^{1}/_{4}$ full or a pond that is $^{2}/_{4}$ full?

9) Gwen spent $^{2}/_{5}$ of a month working on her science fair project while Frank spent $^{3}/_{5}$ of a day. Which amount is less time?

10) In a neighborhood $^{6}/_{9}$ of the residents voted. In the state $^{4}/_{9}$ of the population voted. Which is less?

11) Which is longer? $^{7}/_{8}$ of an inch or $^{4}/_{8}$ of an inch?

12) Which is heavier? A grocery bag of bowling balls that is $^{2}/_{4}$ full or a grocery bag of feathers that is $^{3}/_{4}$ full?

13) A Wal-Mart parking lot is $^{1}/_{3}$ full at 3pm and $^{2}/_{3}$ full at 4pm. Which amount is less?

14) Which is the bigger amount? $^{8}/_{10}$ of ten dollars or $^{5}/_{10}$ of a hundred dollars?

15) Which has more people? A football stadium that is $^{1}/_{10}$ full or a classroom that is $^{7}/_{10}$ full?

Answers

1. _____
2. _____
3. _____
4. _____
5. _____
6. _____
7. _____
8. _____
9. _____
10. _____
11. _____
12. _____
13. _____
14. _____
15. _____

1-10	93	87	80	73	67	60	53	47	40	33
11-15	27	20	13	7	0					

Comparing Fraction Relative Size Name: **Answer Key**

Solve each problem. Answer with the fraction.

1) Which is more full? A dump truck that is $^{1}/_{9}$ full or one that is $^{3}/_{9}$ full?

2) Which is longer? $^{4}/_{10}$ of a minute or $^{2}/_{10}$ of an minute?

3) A bedroom garbage basket weighed $^{5}/_{9}$ of a pound. A bathroom garbage basket weighed $^{3}/_{9}$ of a pound. Which is less?

4) Which is the larger amount? $^{1}/_{4}$ of a dollar or $^{2}/_{4}$ of a dollar?

5) A jogger is running $^{6}/_{8}$ full speed. A car is driving $^{3}/_{8}$ full speed. Which is quicker?

6) A lawn mower gas tank is $^{9}/_{10}$ full. An airplane gas tank is $^{4}/_{10}$ full. Which will take shorter time to fill up?

7) Which is lighter? A shopping cart that is $^{3}/_{6}$ full of sodas or a shopping cart that is $^{1}/_{6}$ full of sodas?

8) Which has less water? A pond that is $^{1}/_{4}$ full or a pond that is $^{2}/_{4}$ full?

9) Gwen spent $^{2}/_{5}$ of a month working on her science fair project while Frank spent $^{3}/_{5}$ of a day. Which amount is less time?

10) In a neighborhood $^{6}/_{9}$ of the residents voted. In the state $^{4}/_{9}$ of the population voted. Which is less?

11) Which is longer? $^{7}/_{8}$ of an inch or $^{4}/_{8}$ of an inch?

12) Which is heavier? A grocery bag of bowling balls that is $^{2}/_{4}$ full or a grocery bag of feathers that is $^{3}/_{4}$ full?

13) A Wal-Mart parking lot is $^{1}/_{3}$ full at 3pm and $^{2}/_{3}$ full at 4pm. Which amount is less?

14) Which is the bigger amount? $^{8}/_{10}$ of ten dollars or $^{5}/_{10}$ of a hundred dollars?

15) Which has more people? A football stadium that is $^{1}/_{10}$ full or a classroom that is $^{7}/_{10}$ full?

Answers

1. $^{3}/_{9}$
2. $^{4}/_{10}$
3. $^{3}/_{9}$
4. $^{2}/_{4}$
5. $^{3}/_{8}$
6. $^{9}/_{10}$
7. $^{1}/_{6}$
8. $^{1}/_{4}$
9. $^{3}/_{5}$
10. $^{6}/_{9}$
11. $^{7}/_{8}$
12. $^{2}/_{4}$
13. $^{1}/_{3}$
14. $^{5}/_{10}$
15. $^{1}/_{10}$

1-10	93	87	80	73	67	60	53	47	40	33
11-15	27	20	13	7	0					

Comparing Fraction Relative Size

Name:

Solve each problem. Answer with the fraction.

1) A bedroom garbage basket weighed $^{3}/_{7}$ of a pound. A bathroom garbage basket weighed $^{1}/_{7}$ of a pound. Which is less?

2) After a year Edward had grown $^{4}/_{6}$ of a foot taller and Nancy had grown $^{1}/_{6}$ of a foot taller. Which is more?

3) Which will have less dirt? A dump truck that is $^{1}/_{5}$ full or a wheelbarrow that is $^{3}/_{5}$ full?

4) Which would feed more people? $^{3}/_{7}$ of a grape or $^{1}/_{7}$ of a watermelon?

5) Which is lighter? A shopping cart that is $^{7}/_{10}$ full of pillows or a shopping cart that is $^{5}/_{10}$ full of sodas?

6) Which will be quieter? When a stereo is $^{2}/_{3}$ full volume or when it is $^{1}/_{3}$ full volume?

7) Vanessa spent $^{1}/_{5}$ of a month working on her science fair project while Frank spent $^{3}/_{5}$ of a day. Which amount is less time?

8) A jogger is running $^{3}/_{4}$ full speed. A car is driving $^{1}/_{4}$ full speed. Which is quicker?

9) Which is shorter? $^{2}/_{5}$ of an meter or $^{3}/_{5}$ of a meter?

10) Which is heavier? A grocery bag of bowling balls that is $^{1}/_{10}$ full or a grocery bag of feathers that is $^{3}/_{10}$ full?

11) Which is the bigger amount? $^{3}/_{4}$ of a dollar or $^{2}/_{4}$ of a dollar?

12) Which is the shorter? A glass of water that is $^{1}/_{4}$ of a foot tall or a glass of lemonade that is $^{3}/_{4}$ of a foot tall?

13) Which is heavier? $^{2}/_{3}$ of a pound or $^{1}/_{3}$ of a ton?

14) Which is the larger amount? $^{4}/_{10}$ of a dollar or $^{1}/_{10}$ of a dollar?

15) Which has fewer people? A football stadium that is $^{2}/_{10}$ full or a classroom that is $^{7}/_{10}$ full?

Answers

1. _____
2. _____
3. _____
4. _____
5. _____
6. _____
7. _____
8. _____
9. _____
10. _____
11. _____
12. _____
13. _____
14. _____
15. _____

1-10	93	87	80	73	67	60	53	47	40	33
11-15	27	20	13	7	0					

Solve each problem. Answer with the fraction.

1) A bedroom garbage basket weighed $^{3}/_{7}$ of a pound. A bathroom garbage basket weighed $^{1}/_{7}$ of a pound. Which is less?

2) After a year Edward had grown $^{4}/_{6}$ of a foot taller and Nancy had grown $^{1}/_{6}$ of a foot taller. Which is more?

3) Which will have less dirt? A dump truck that is $^{1}/_{5}$ full or a wheelbarrow that is $^{3}/_{5}$ full?

4) Which would feed more people? $^{3}/_{7}$ of a grape or $^{1}/_{7}$ of a watermelon?

5) Which is lighter? A shopping cart that is $^{7}/_{10}$ full of pillows or a shopping cart that is $^{5}/_{10}$ full of sodas?

6) Which will be quieter? When a stereo is $^{2}/_{3}$ full volume or when it is $^{1}/_{3}$ full volume?

7) Vanessa spent $^{1}/_{5}$ of a month working on her science fair project while Frank spent $^{3}/_{5}$ of a day. Which amount is less time?

8) A jogger is running $^{3}/_{4}$ full speed. A car is driving $^{1}/_{4}$ full speed. Which is quicker?

9) Which is shorter? $^{2}/_{5}$ of an meter or $^{3}/_{5}$ of a meter?

10) Which is heavier? A grocery bag of bowling balls that is $^{1}/_{10}$ full or a grocery bag of feathers that is $^{3}/_{10}$ full?

11) Which is the bigger amount? $^{3}/_{4}$ of a dollar or $^{2}/_{4}$ of a dollar?

12) Which is the shorter? A glass of water that is $^{1}/_{4}$ of a foot tall or a glass of lemonade that is $^{3}/_{4}$ of a foot tall?

13) Which is heavier? $^{2}/_{3}$ of a pound or $^{1}/_{3}$ of a ton?

14) Which is the larger amount? $^{4}/_{10}$ of a dollar or $^{1}/_{10}$ of a dollar?

15) Which has fewer people? A football stadium that is $^{2}/_{10}$ full or a classroom that is $^{7}/_{10}$ full?

Answers

1. $^{1}/_{7}$
2. $^{4}/_{6}$
3. $^{3}/_{5}$
4. $^{1}/_{7}$
5. $^{7}/_{10}$
6. $^{1}/_{3}$
7. $^{3}/_{5}$
8. $^{1}/_{4}$
9. $^{2}/_{5}$
10. $^{1}/_{10}$
11. $^{3}/_{4}$
12. $^{1}/_{4}$
13. $^{1}/_{3}$
14. $^{4}/_{10}$
15. $^{7}/_{10}$

1-10	93	87	80	73	67	60	53	47	40	33
11-15	27	20	13	7	0					

Comparing Fraction Relative Size

Name:

Solve each problem. Answer with the fraction.

1) A jogger is running $^{5}/_{7}$ full speed. A car is driving $^{4}/_{7}$ full speed. Which is slower?

2) Which is heavier? $^{6}/_{10}$ of a gram or $^{5}/_{10}$ of a kilogram?

3) Which will be louder? When a stereo is $^{3}/_{4}$ full volume or when it is $^{1}/_{4}$ full volume?

4) Which is heavier? $^{3}/_{8}$ of a pound or $^{1}/_{8}$ of a ton?

5) Faye spent $^{4}/_{9}$ of a month working on her science fair project while Tom spent $^{5}/_{9}$ of a day. Which amount is less time?

6) Which is longer? $^{9}/_{10}$ of an meter or $^{4}/_{10}$ of a meter?

7) Which has more people? A football stadium when it is $^{8}/_{10}$ full or when it is $^{9}/_{10}$ full?

8) A bedroom garbage basket weighed $^{2}/_{4}$ of a pound. A bathroom garbage basket weighed $^{3}/_{4}$ of a pound. Which is less?

9) A Wal-Mart parking lot is $^{2}/_{3}$ full at 3pm and $^{1}/_{3}$ full at 4pm. Which amount is more?

10) Which is lighter? A $^{2}/_{8}$ pound red bowling ball or a $^{6}/_{8}$ pound blue bowling ball?

11) Which has more people? A school bus that is $^{1}/_{6}$ full or a car that is $^{4}/_{6}$ full?

12) Which is shorter? $^{2}/_{3}$ of a minute or $^{1}/_{3}$ of an minute?

13) In a neighborhood $^{2}/_{8}$ of the residents voted. In the state $^{1}/_{8}$ of the population voted. Which is more?

14) Which is shorter? $^{3}/_{6}$ of a minute or $^{2}/_{6}$ of an hour?

15) Which has less water? A swimming pool that is $^{7}/_{9}$ full or one that is $^{5}/_{9}$ full?

Answers

1. _____
2. _____
3. _____
4. _____
5. _____
6. _____
7. _____
8. _____
9. _____
10. _____
11. _____
12. _____
13. _____
14. _____
15. _____

1-10	93	87	80	73	67	60	53	47	40	33
11-15	27	20	13	7	0					

Comparing Fraction Relative Size Name: **Answer Key**

Solve each problem. Answer with the fraction.

1) A jogger is running $^{5}/_{7}$ full speed. A car is driving $^{4}/_{7}$ full speed. Which is slower?

2) Which is heavier? $^{6}/_{10}$ of a gram or $^{5}/_{10}$ of a kilogram?

3) Which will be louder? When a stereo is $^{3}/_{4}$ full volume or when it is $^{1}/_{4}$ full volume?

4) Which is heavier? $^{3}/_{8}$ of a pound or $^{1}/_{8}$ of a ton?

5) Faye spent $^{4}/_{9}$ of a month working on her science fair project while Tom spent $^{5}/_{9}$ of a day. Which amount is less time?

6) Which is longer? $^{9}/_{10}$ of an meter or $^{4}/_{10}$ of a meter?

7) Which has more people? A football stadium when it is $^{8}/_{10}$ full or when it is $^{9}/_{10}$ full?

8) A bedroom garbage basket weighed $^{2}/_{4}$ of a pound. A bathroom garbage basket weighed $^{3}/_{4}$ of a pound. Which is less?

9) A Wal-Mart parking lot is $^{2}/_{3}$ full at 3pm and $^{1}/_{3}$ full at 4pm. Which amount is more?

10) Which is lighter? A $^{2}/_{8}$ pound red bowling ball or a $^{6}/_{8}$ pound blue bowling ball?

11) Which has more people? A school bus that is $^{1}/_{6}$ full or a car that is $^{4}/_{6}$ full?

12) Which is shorter? $^{2}/_{3}$ of a minute or $^{1}/_{3}$ of an minute?

13) In a neighborhood $^{2}/_{8}$ of the residents voted. In the state $^{1}/_{8}$ of the population voted. Which is more?

14) Which is shorter? $^{3}/_{6}$ of a minute or $^{2}/_{6}$ of an hour?

15) Which has less water? A swimming pool that is $^{7}/_{9}$ full or one that is $^{5}/_{9}$ full?

Answers

1. $^{5}/_{7}$
2. $^{5}/_{10}$
3. $^{3}/_{4}$
4. $^{1}/_{8}$
5. $^{5}/_{9}$
6. $^{9}/_{10}$
7. $^{9}/_{10}$
8. $^{2}/_{4}$
9. $^{2}/_{3}$
10. $^{2}/_{8}$
11. $^{1}/_{6}$
12. $^{1}/_{3}$
13. $^{1}/_{8}$
14. $^{3}/_{6}$
15. $^{5}/_{9}$

1-10	93	87	80	73	67	60	53	47	40	33
11-15	27	20	13	7	0					

Solve each problem. Answer with the fraction.

1) A bedroom garbage can weighed $^{2}/_{5}$ of a pound. A bathroom garbage can weighed $^{4}/_{5}$ of a pound. Which is more?

2) Which has more people? A school bus that is $^{1}/_{4}$ full or a car that is $^{3}/_{4}$ full?

3) Which has less water? A swimming pool that is $^{1}/_{4}$ full or a glass that is $^{2}/_{4}$ full?

4) In a neighborhood $^{6}/_{7}$ of the residents voted. In the state $^{2}/_{7}$ of the population voted. Which is less?

5) Which is heavier? A grocery bag of bowling balls that is $^{1}/_{9}$ full or a grocery bag of feathers that is $^{2}/_{9}$ full?

6) Which is heavier? $^{5}/_{8}$ of a pound or $^{1}/_{8}$ of a pound?

7) Which has fewer people? A football stadium that is $^{1}/_{5}$ full or a classroom that is $^{3}/_{5}$ full?

8) Which is the smaller amount? $^{2}/_{4}$ of a dollar or $^{1}/_{4}$ of a dollar?

9) Which is less full? A dump truck that is $^{5}/_{8}$ full or one that is $^{4}/_{8}$ full?

10) A Wal-Mart parking lot is $^{1}/_{3}$ full at 3pm and $^{2}/_{3}$ full at 4pm. Which amount is less?

11) Which is lighter? $^{2}/_{10}$ of a gram or $^{4}/_{10}$ of a gram?

12) Jogger A ran $^{3}/_{6}$ of a mile in 10 minutes. Jogger B ran $^{5}/_{6}$ of a mile in 10 minutes. Which is the greater distance?

13) Which is the bigger amount? $^{1}/_{4}$ of a dollar or $^{2}/_{4}$ of a dollar?

14) Faye spent $^{2}/_{4}$ of a month working on her science fair project while Roger spent $^{3}/_{4}$ of a day. Which amount is more time?

15) Which has the greater capacity? $^{14}/_{16}$ of a cup or $^{5}/_{16}$ of a gallon?

Answers

1. _____
2. _____
3. _____
4. _____
5. _____
6. _____
7. _____
8. _____
9. _____
10. _____
11. _____
12. _____
13. _____
14. _____
15. _____

1-10	93	87	80	73	67	60	53	47	40	33
11-15	27	20	13	7	0					

Comparing Fraction Relative Size Name: **Answer Key**

Solve each problem. Answer with the fraction.

1) A bedroom garbage can weighed $^{2}/_{5}$ of a pound. A bathroom garbage can weighed $^{4}/_{5}$ of a pound. Which is more?

2) Which has more people? A school bus that is $^{1}/_{4}$ full or a car that is $^{3}/_{4}$ full?

3) Which has less water? A swimming pool that is $^{1}/_{4}$ full or a glass that is $^{2}/_{4}$ full?

4) In a neighborhood $^{6}/_{7}$ of the residents voted. In the state $^{2}/_{7}$ of the population voted. Which is less?

5) Which is heavier? A grocery bag of bowling balls that is $^{1}/_{9}$ full or a grocery bag of feathers that is $^{2}/_{9}$ full?

6) Which is heavier? $^{5}/_{8}$ of a pound or $^{1}/_{8}$ of a pound?

7) Which has fewer people? A football stadium that is $^{1}/_{5}$ full or a classroom that is $^{3}/_{5}$ full?

8) Which is the smaller amount? $^{2}/_{4}$ of a dollar or $^{1}/_{4}$ of a dollar?

9) Which is less full? A dump truck that is $^{5}/_{8}$ full or one that is $^{4}/_{8}$ full?

10) A Wal-Mart parking lot is $^{1}/_{3}$ full at 3pm and $^{2}/_{3}$ full at 4pm. Which amount is less?

11) Which is lighter? $^{2}/_{10}$ of a gram or $^{4}/_{10}$ of a gram?

12) Jogger A ran $^{3}/_{6}$ of a mile in 10 minutes. Jogger B ran $^{5}/_{6}$ of a mile in 10 minutes. Which is the greater distance?

13) Which is the bigger amount? $^{1}/_{4}$ of a dollar or $^{2}/_{4}$ of a dollar?

14) Faye spent $^{2}/_{4}$ of a month working on her science fair project while Roger spent $^{3}/_{4}$ of a day. Which amount is more time?

15) Which has the greater capacity? $^{14}/_{16}$ of a cup or $^{5}/_{16}$ of a gallon?

Answers

1. $^{4}/_{5}$
2. $^{1}/_{4}$
3. $^{2}/_{4}$
4. $^{6}/_{7}$
5. $^{1}/_{9}$
6. $^{5}/_{8}$
7. $^{3}/_{5}$
8. $^{1}/_{4}$
9. $^{4}/_{8}$
10. $^{1}/_{3}$
11. $^{2}/_{10}$
12. $^{5}/_{6}$
13. $^{2}/_{4}$
14. $^{2}/_{4}$
15. $^{5}/_{16}$

1-10	93	87	80	73	67	60	53	47	40	33
11-15	27	20	13	7	0					

Comparing Fraction Relative Size

Name:

Solve each problem. Answer with the fraction.

1) Which is longer? $^{3}/_{4}$ of an inch or $^{1}/_{4}$ of a mile?

2) Which will have more dirt? A dump truck that is $^{2}/_{8}$ full or a wheelbarrow that is $^{3}/_{8}$ full?

3) Rachel spent $^{5}/_{7}$ of a week working on her science fair project while Victor spent $^{6}/_{7}$ of a week on his project. Which amount is less time?

4) Amy drank $^{2}/_{4}$ of a can of diet soda. Kaleb drank $^{1}/_{4}$ of a can of regular soda. Which amount is more?

5) A bag of lemons made $^{1}/_{8}$ of a gallon of lemon juice. A bag of oranges made $^{4}/_{8}$ of a gallon of orange juice. Which amount is less?

6) A home driveway is $^{2}/_{3}$ full. A Wal-Mart parking lot is $^{1}/_{3}$ full. Which has less cars?

7) Which has less people? A car that is $^{3}/_{4}$ full or a car that is $^{2}/_{4}$ full?

8) Which has the lower capacity? $^{4}/_{5}$ of a milliliter or $^{3}/_{5}$ of a liter?

9) Which will be quieter? When a stereo is $^{2}/_{3}$ full volume or when it is $^{1}/_{3}$ full volume?

10) Which is longer? $^{1}/_{4}$ of a minute or $^{2}/_{4}$ of an minute?

11) Which is the bigger amount? $^{3}/_{4}$ of ten dollars or $^{2}/_{4}$ of a hundred dollars?

12) Which has less water? A swimming pool that is $^{1}/_{4}$ full or a glass that is $^{2}/_{4}$ full?

13) Which is longer? $^{1}/_{5}$ of an meter or $^{4}/_{5}$ of a meter?

14) A kitchen garbage can is $^{4}/_{5}$ full. A garbage truck is $^{3}/_{5}$ full. Which is less full?

15) Which is heavier? A shopping cart that is $^{7}/_{9}$ full of pillows or a shopping cart that is $^{5}/_{9}$ full of sodas?

Answers

1. _____
2. _____
3. _____
4. _____
5. _____
6. _____
7. _____
8. _____
9. _____
10. _____
11. _____
12. _____
13. _____
14. _____
15. _____

1-10	93	87	80	73	67	60	53	47	40	33
11-15	27	20	13	7	0					

Comparing Fraction Relative Size

Name: **Answer Key**

Solve each problem. Answer with the fraction.

1) Which is longer? $^{3}/_{4}$ of an inch or $^{1}/_{4}$ of a mile?

2) Which will have more dirt? A dump truck that is $^{2}/_{8}$ full or a wheelbarrow that is $^{3}/_{8}$ full?

3) Rachel spent $^{5}/_{7}$ of a week working on her science fair project while Victor spent $^{6}/_{7}$ of a week on his project. Which amount is less time?

4) Amy drank $^{2}/_{4}$ of a can of diet soda. Kaleb drank $^{1}/_{4}$ of a can of regular soda. Which amount is more?

5) A bag of lemons made $^{1}/_{8}$ of a gallon of lemon juice. A bag of oranges made $^{4}/_{8}$ of a gallon of orange juice. Which amount is less?

6) A home driveway is $^{2}/_{3}$ full. A Wal-Mart parking lot is $^{1}/_{3}$ full. Which has less cars?

7) Which has less people? A car that is $^{3}/_{4}$ full or a car that is $^{2}/_{4}$ full?

8) Which has the lower capacity? $^{4}/_{5}$ of a milliliter or $^{3}/_{5}$ of a liter?

9) Which will be quieter? When a stereo is $^{2}/_{3}$ full volume or when it is $^{1}/_{3}$ full volume?

10) Which is longer? $^{1}/_{4}$ of a minute or $^{2}/_{4}$ of an minute?

11) Which is the bigger amount? $^{3}/_{4}$ of ten dollars or $^{2}/_{4}$ of a hundred dollars?

12) Which has less water? A swimming pool that is $^{1}/_{4}$ full or a glass that is $^{2}/_{4}$ full?

13) Which is longer? $^{1}/_{5}$ of an meter or $^{4}/_{5}$ of a meter?

14) A kitchen garbage can is $^{4}/_{5}$ full. A garbage truck is $^{3}/_{5}$ full. Which is less full?

15) Which is heavier? A shopping cart that is $^{7}/_{9}$ full of pillows or a shopping cart that is $^{5}/_{9}$ full of sodas?

Answers

1. $^{1}/_{4}$
2. $^{2}/_{8}$
3. $^{5}/_{7}$
4. $^{2}/_{4}$
5. $^{1}/_{8}$
6. $^{2}/_{3}$
7. $^{2}/_{4}$
8. $^{4}/_{5}$
9. $^{1}/_{3}$
10. $^{2}/_{4}$
11. $^{2}/_{4}$
12. $^{2}/_{4}$
13. $^{4}/_{5}$
14. $^{4}/_{5}$
15. $^{5}/_{9}$

1-10	93	87	80	73	67	60	53	47	40	33
11-15	27	20	13	7	0					

Comparing Fraction Relative Size

Name:

Solve each problem. Answer with the fraction.

1) A bedroom garbage can weighed $^{4}/_{6}$ of a pound. A bathroom garbage can weighed $^{5}/_{6}$ of a pound. Which is more?

2) Gwen spent $^{2}/_{8}$ of a month working on her science fair project while Kaleb spent $^{7}/_{8}$ of a day. Which amount is more time?

3) Which is longer? $^{3}/_{4}$ of a minute or $^{2}/_{4}$ of an hour?

4) Which is the smaller amount? $^{1}/_{4}$ of a dollar or $^{2}/_{4}$ of a dollar?

5) Which will have more dirt? A dump truck that is $^{2}/_{8}$ full or a wheelbarrow that is $^{4}/_{8}$ full?

6) Which has the smaller capacity? $^{2}/_{4}$ of a gallon or $^{1}/_{4}$ of a gallon?

7) Which has less people? A school bus that is $^{2}/_{4}$ full or a car that is $^{3}/_{4}$ full?

8) After a year Henry had grown $^{4}/_{6}$ of a foot taller and Katie had grown $^{2}/_{6}$ of a foot taller. Which is more?

9) Which is lighter? $^{6}/_{8}$ of a pound or $^{5}/_{8}$ of a pound?

10) Which is heavier? $^{4}/_{5}$ of a gram or $^{1}/_{5}$ of a gram?

11) A lawn mower gas tank is $^{3}/_{5}$ full. An airplane gas tank is $^{2}/_{5}$ full. Which will take shorter time to fill up?

12) Which is shorter? $^{6}/_{10}$ of an millimeter or $^{3}/_{10}$ of a meter?

13) Which is shorter? $^{5}/_{6}$ of a day or $^{2}/_{6}$ of an year?

14) Which has more people? A football stadium that is $^{1}/_{3}$ full or a classroom that is $^{2}/_{3}$ full?

15) Which is shorter? $^{1}/_{16}$ of an inch or $^{9}/_{16}$ of an inch?

Answers

1. _____
2. _____
3. _____
4. _____
5. _____
6. _____
7. _____
8. _____
9. _____
10. _____
11. _____
12. _____
13. _____
14. _____
15. _____

1-10	93	87	80	73	67	60	53	47	40	33
11-15	27	20	13	7	0					

Solve each problem. Answer with the fraction.

1) A bedroom garbage can weighed $^{4}/_{6}$ of a pound. A bathroom garbage can weighed $^{5}/_{6}$ of a pound. Which is more?

2) Gwen spent $^{2}/_{8}$ of a month working on her science fair project while Kaleb spent $^{7}/_{8}$ of a day. Which amount is more time?

3) Which is longer? $^{3}/_{4}$ of a minute or $^{2}/_{4}$ of an hour?

4) Which is the smaller amount? $^{1}/_{4}$ of a dollar or $^{2}/_{4}$ of a dollar?

5) Which will have more dirt? A dump truck that is $^{2}/_{8}$ full or a wheelbarrow that is $^{4}/_{8}$ full?

6) Which has the smaller capacity? $^{2}/_{4}$ of a gallon or $^{1}/_{4}$ of a gallon?

7) Which has less people? A school bus that is $^{2}/_{4}$ full or a car that is $^{3}/_{4}$ full?

8) After a year Henry had grown $^{4}/_{6}$ of a foot taller and Katie had grown $^{2}/_{6}$ of a foot taller. Which is more?

9) Which is lighter? $^{6}/_{8}$ of a pound or $^{5}/_{8}$ of a pound?

10) Which is heavier? $^{4}/_{5}$ of a gram or $^{1}/_{5}$ of a gram?

11) A lawn mower gas tank is $^{3}/_{5}$ full. An airplane gas tank is $^{2}/_{5}$ full. Which will take shorter time to fill up?

12) Which is shorter? $^{6}/_{10}$ of an millimeter or $^{3}/_{10}$ of a meter?

13) Which is shorter? $^{5}/_{6}$ of a day or $^{2}/_{6}$ of an year?

14) Which has more people? A football stadium that is $^{1}/_{3}$ full or a classroom that is $^{2}/_{3}$ full?

15) Which is shorter? $^{1}/_{16}$ of an inch or $^{9}/_{16}$ of an inch?

Answers

1. $^{5}/_{6}$
2. $^{2}/_{8}$
3. $^{2}/_{4}$
4. $^{1}/_{4}$
5. $^{2}/_{8}$
6. $^{1}/_{4}$
7. $^{3}/_{4}$
8. $^{4}/_{6}$
9. $^{5}/_{8}$
10. $^{4}/_{5}$
11. $^{3}/_{5}$
12. $^{6}/_{10}$
13. $^{5}/_{6}$
14. $^{1}/_{3}$
15. $^{1}/_{16}$

1-10	93	87	80	73	67	60	53	47	40	33
11-15	27	20	13	7	0					